I created this for Bear Week~ have a yummy time practicing counting, graphing and the concepts of least and most.

Gummy Bear Graph						
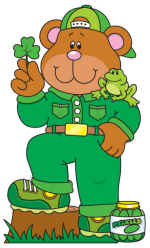						
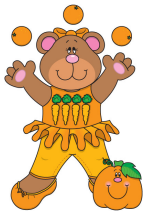						
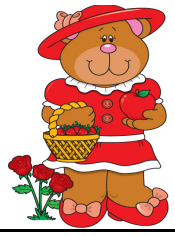						
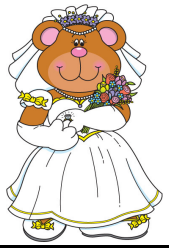						
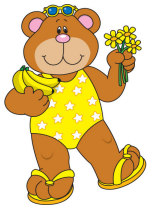						
How many bears do you have all together?						
Which color bear do you have the most of?						
Which color bear do you have the least of?						